Fiche géométrie 19 mai

Le triangle rectangle

Un triangle qui a un angle droit s'appelle un triangle rectangle .

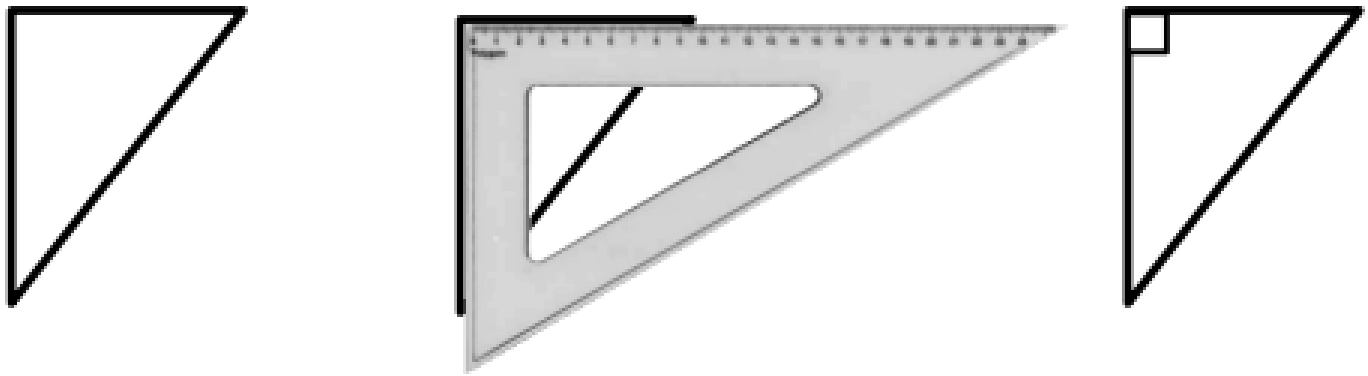

J'utilise mon équerre .

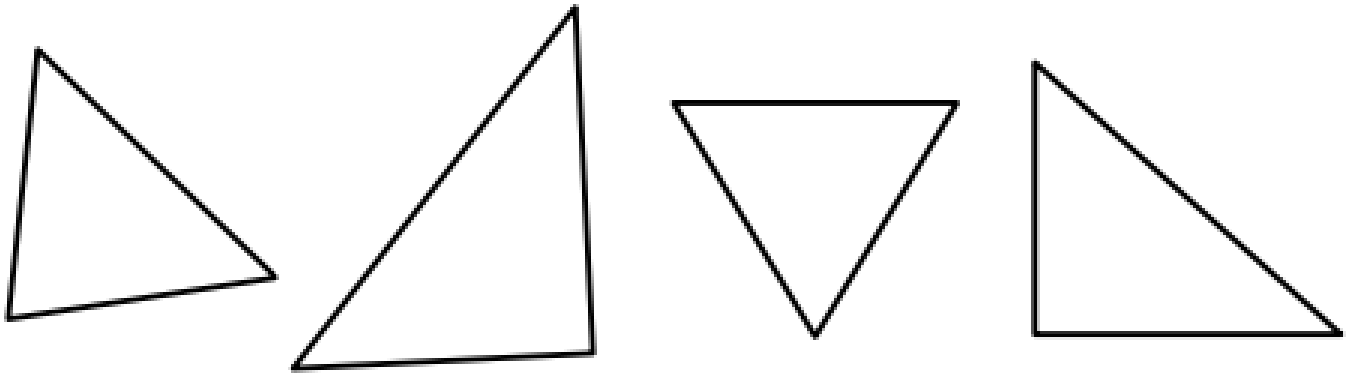

Cherche et entoure les triangles rectangles :

Dessine les triangles rectangles sur le quadrillage de droite :

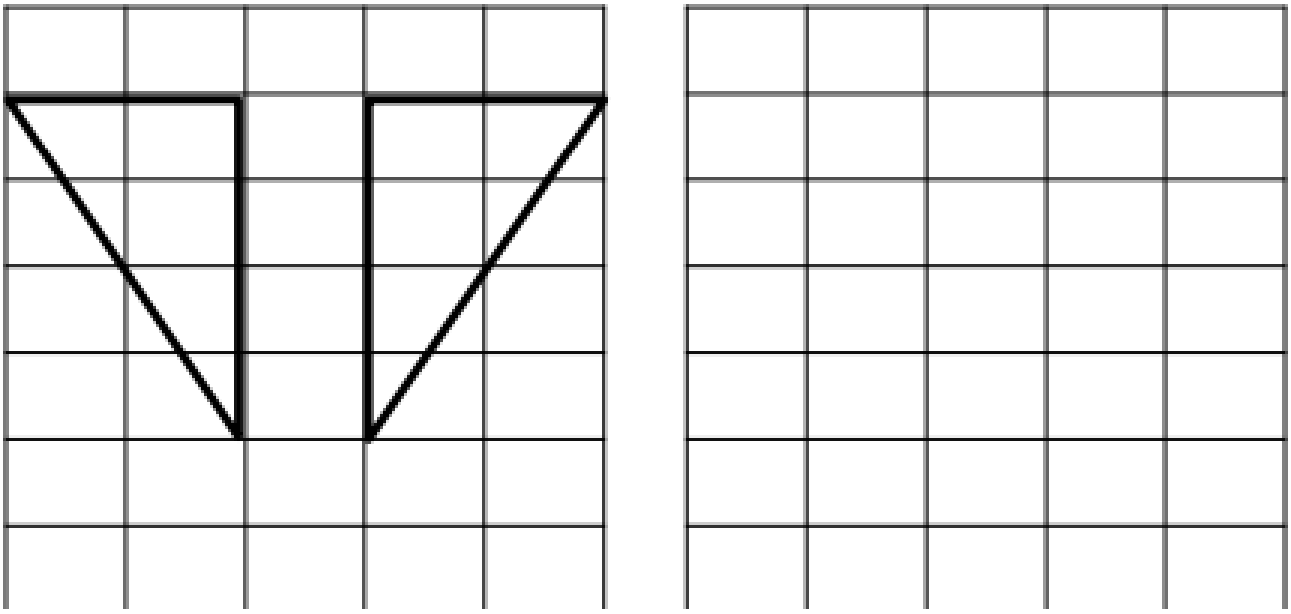

ReCreatisse.com